Name _____ Geologic Blocks: 103 Worksheet

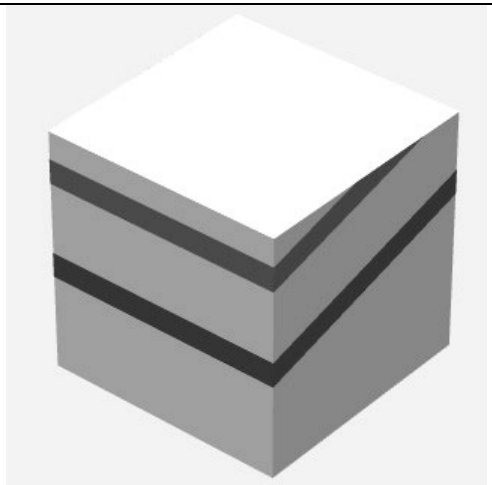	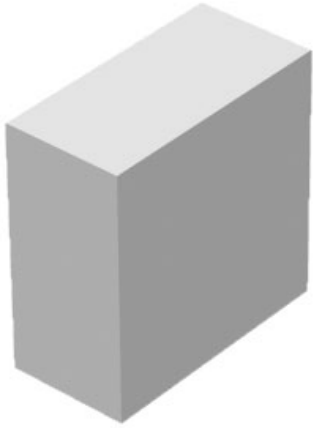	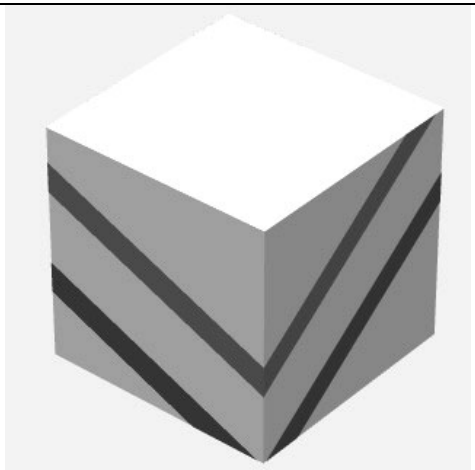
L-1 Sketch	L-2 Sketch	L-3 Sketch
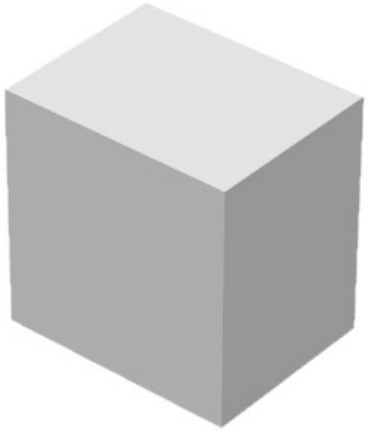	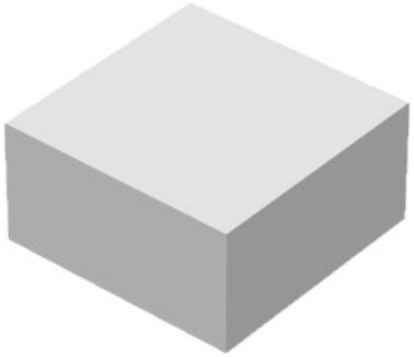	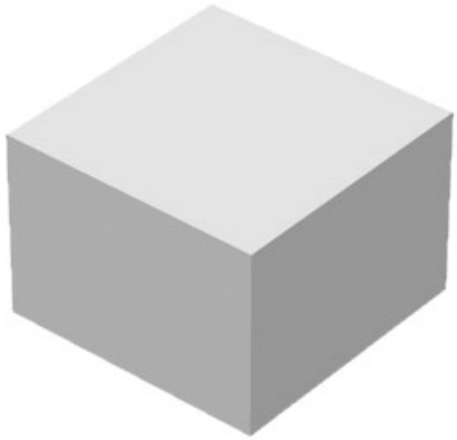
F-1 Sketch	F-2 Sketch	F-3 Sketch

Name _____ Geologic Blocks: 103 Worksheet

Direction of faulting: Visual clues used:	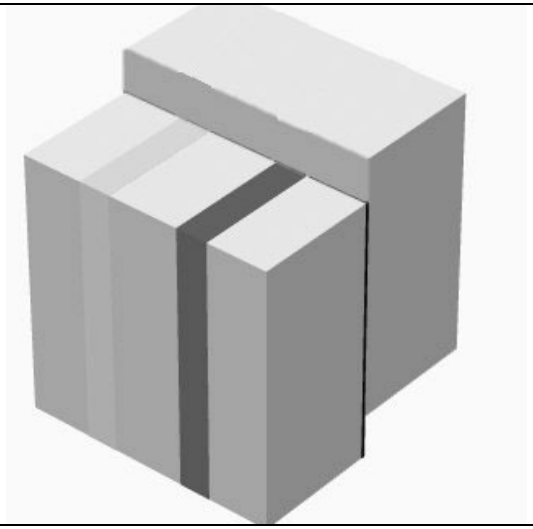	
Ft-1 Describe	Ft-2 Sketch	I-1 Describe
1. 2. 3. 4.	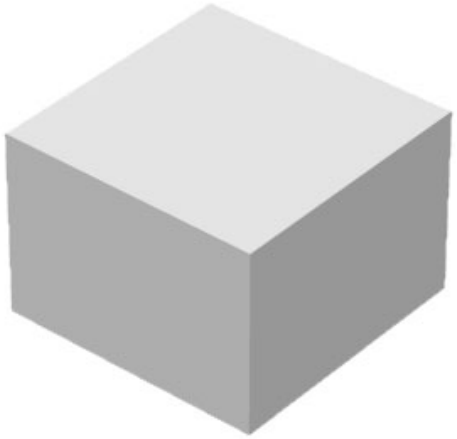	
I-2 List Order of Events (old to young)	U-1 Sketch	