Name _____ Geologic Blocks: Layers Worksheet

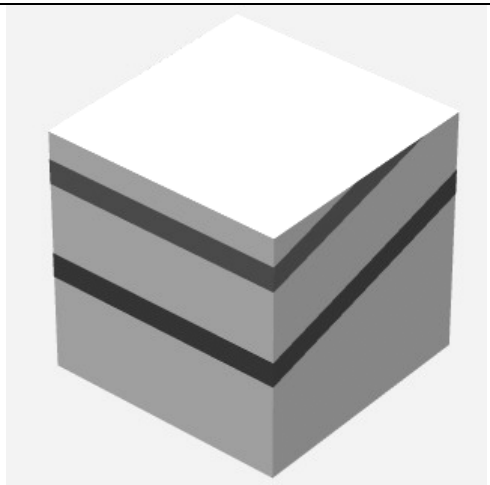	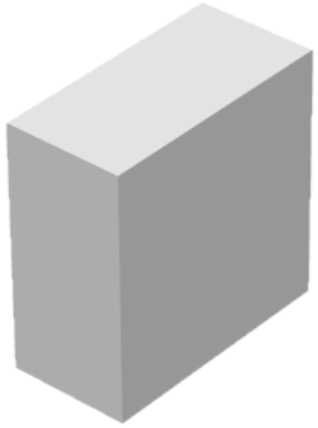	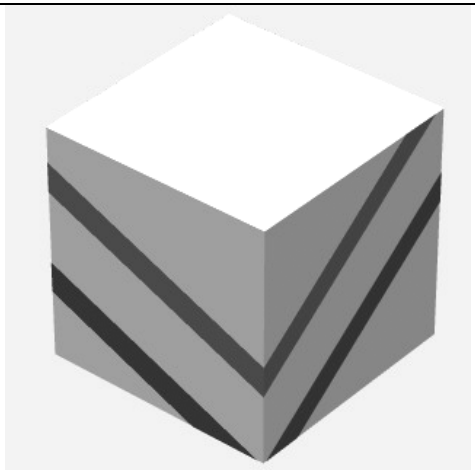
L-1 Sketch	L-2 Sketch	L-3 Sketch
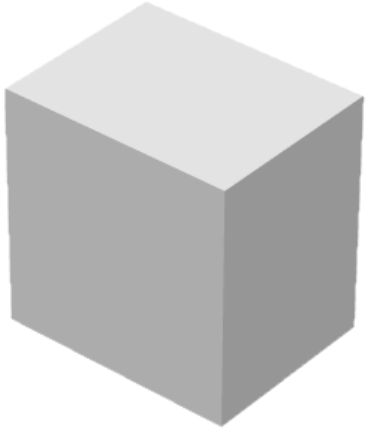	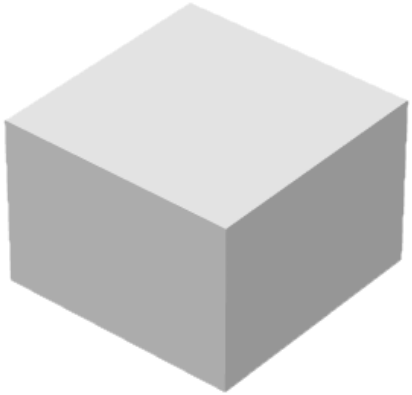	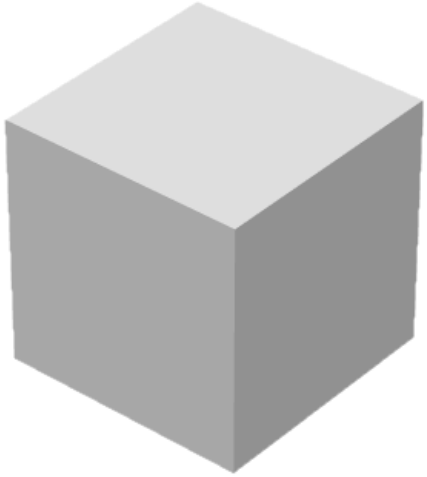
L-4 Sketch	L-5 Sketch	L-6 Sketch